ATOMIC ENERGY EDUCATION SOCIETY

Anushaktinagar , Mumbai

TERM -1, (2017-18)

Date of Examination: 12th , September, 2017

Subject: EVS Time: 3 hours Max. Marks: 80

Class: IV Section: _____ Roll No. _____

Name: _____

Invigilators signature: _____

Marks obtained:_____

Examiner's signature: _____

Checker's signature: _____

I. Knowledge 35 marks

I.A.(i).Choose the correct answer from the bracket and fill in the blanks.

(1x5=5marks)

1. A _____ is a kind of wooden boat. (**vallam /trolley**)

2. Karnam Malleswari is a _____.(**weight lifter / boxer**)

3. A_____ bee lays eggs**.(male /queen)**

4. A group of elephant is called a _____ **.(pride / herd)**

5. Jodhpur is in _____. (**Rajasthan / Gujarat)**

I.A.(ii) . Match the following. **(1x5=5marks)**

(A)	**(B)**
1. Madhubani painting	a. Kabaddi
2. Hu-tu-tu	b. Bihar
3. Marathi	c. Goa
4. Gandhidham	d. Maharashtra
5. Madgaon	e. Gujarat

I.B.(i). Give any two examples **(1x5=5marks)**

1. Things sold at the railway station.

_____ _____

2. Insects that live in a group.

_____ _____

3. Animals whose ears cannot be seen.

_____ _____

4. Flowers that are used to make scent.

_____ _____

5. Games in which central line is very important.

_____ _____

I.B.(ii). Name the following. Choose and write the answer from the help box .

(pollen grains , egret , tunnel, pulley, porter) (1x5= 5 marks)

1. It is a simple machine that makes our work easier. It is used to draw a bucket of water from well. _____

2. It is a bird that sits on buffalo and eats the insect on buffalo's body._____

3.The yellow powdery substance in a flower . _____

4. A way built through the mountains. It is very dark inside it._____

5. The person who carries the luggage of the passengers at the railway station. _____

I.C.(i). Answer the following in one or two sentences. (1x5 = 5marks)

1. Where is the valley of flowers located ?

_____

_____

2.What was the reason for change in Nimmi's family ?

_____

_____

3. Imagine that you are going on a long train journey. Write any four things that you will take with you to help pass the time?

_____

_____

4. What do elephants eat ?

_____

_____

5. What is a jugad ?

_____

_____

I.C.(ii). Give reason. (1x5=5marks)

1. Why do elephants play in mud and water ?

_____

_____

2. Why was the sound of the train changed-khud,khud…. when the train was crossing a river, on a very long bridge?

_____

_____

_____

3. Why in olden days people used the mixture of cow dung and mud to coat the floor of their house?

_____

_____

_____

4.Why is kabaddi called a rough game ?

_____

_____

_____

5. Why can't we see bird's ears ?

_____

_____

_____

I.D .(i).Name the area where you find Khejadi trees ? Write any two uses of this tree.

2 ½ Marks

_____

_____

_____

_____

_____

I.

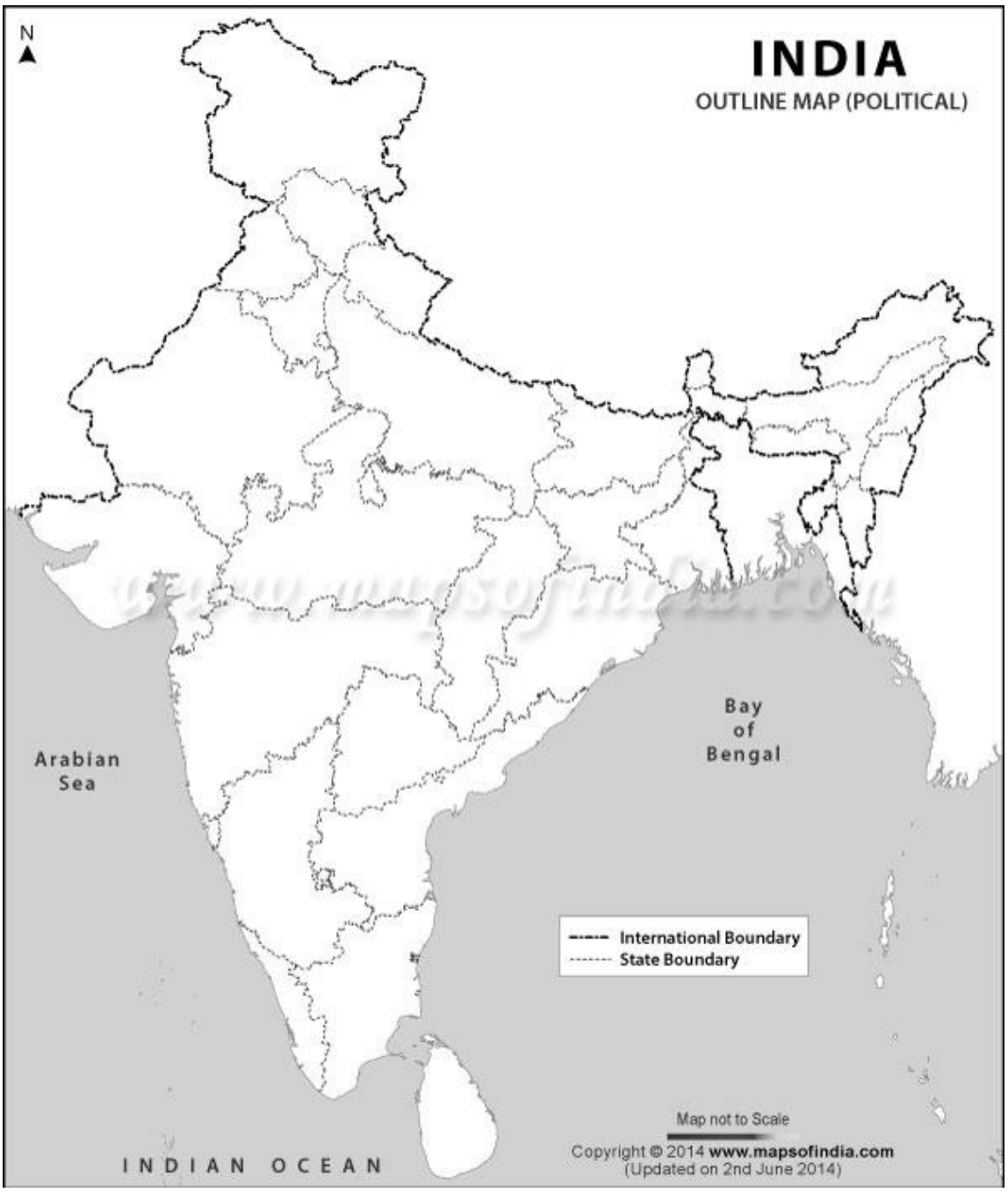

D .(ii). On the given map of India, name and shade the following states.

(½ x 5 = 2 ½ marks)

1.Rajasthan 2.Kerala 3.Maharashtra

4.Assam 5.Uttar Pradesh

N
INDIA
OUTLINE MAP (POLITICAL)
Arabian Sea
Bay of Bengal
International Boundary
State Boundary
Map not to Scale
Copyright © 2014 www.mapsofindia.com
(Updated on 2nd June 2014)
INDIAN OCEAN

II Understanding(25 marks)

II.A.(i).Strike off the wrong answer and fill in the blanks with the correct answer . (1x5= 5 marks)

1.People living in Khejadli village are called _____.

(Bishnois / Khejadi)

2.A _____ checks the tickets of the passengers in a train.

(porter / ticket collector)

3._____ is our national animal. **(Lion / Tiger)**

4.Omana got down at _____ station**. (Kozhikode / Kottayam)**

5.We celebrate _____ day on 15th August every year.

(Independence / Republic)

II.A.(ii) Circle the correct answer and fill in the blanks. (1x5= 5 marks)

1. One who fits taps and pipes in your house is a _____.

electrician carpenter architect plumber

2. Amrita gave her life to save _____.

tigers trees books honeybees

3. A _____ is an open box made of wood attached with a rope.

trolley pulley jugad ferry

4. Animal that gives birth to young one is _____.

hen crocodile pig frog

5. Animal whose ear cannot be seen is _____.

elephant cow rabbit snake

II.B.(i) Identify the pictures and write the names using the clue given in the bracket. (1x5= 5marks)

1. 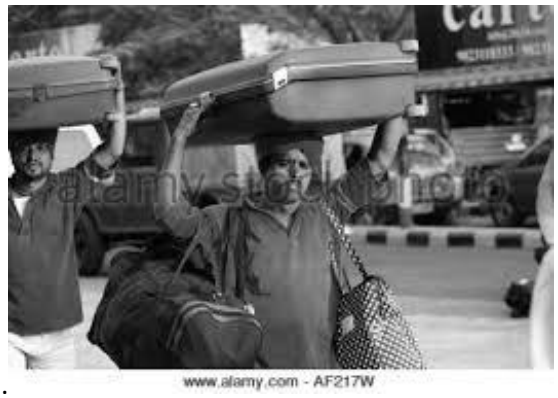

----------(Person at railwaystation)

2. 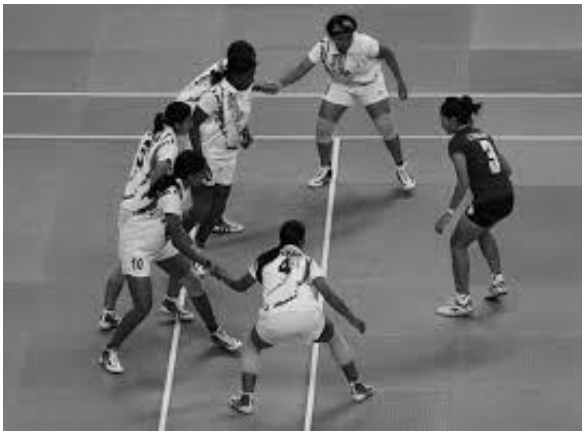
----------(game)

3. 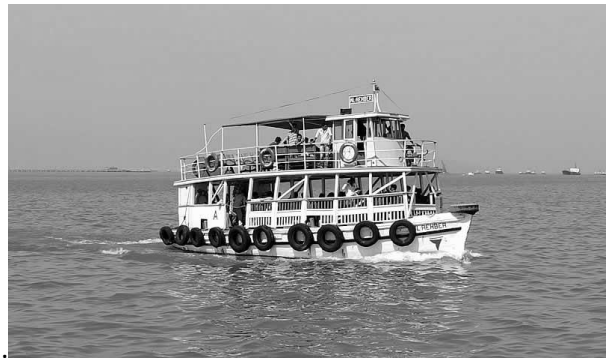
----------(water transport)

4. 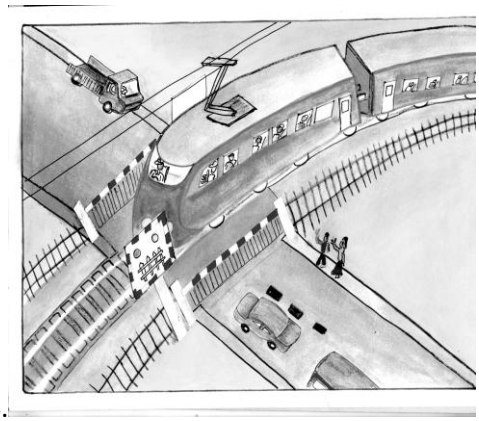 ----------(crossing)

5. 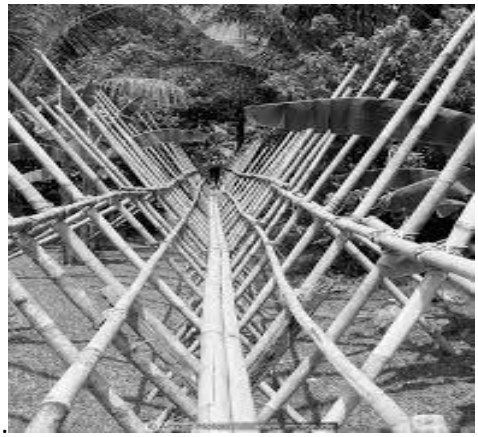 ----------(bridge)

II.B.(ii). Give any two examples . **(1x5=5marks)**

1. Flowers that can be eaten.

_____ _____

2. Animals with pattern on their skin.

_____ _____

3. States that Omana travelled in her journey.

_____ _____

4. Flowers that grow on water plants.

_____ _____

5.Games in which touching a player is very important.

_____ _____

II.C.(i) Look at the picture of railway ticket. Find the following information on the ticket and write down. **(½ x 5 = 2 ½ marks)**

शुभ यात्रा HAPPY JOURNEY

पी एन आर नं. PNR NO.	गाड़ी नं. TRAIN NO.	तिथि DATE	कि.मी. K.M.	वयस्क ADULT	बच्चे CHILD	टिकट नं. TICKET NO.
433-8761670	12621	26-02-2012	1090	4	0	07986155

श्रेणी CLASS — TATKAL SEWA JOURNEY CUM RESERVATION TICKET FRS-CSTM — से आरक्षित

शाया नागपुर नयी दिल्ली

SL NAGPUR NEW DELHI तक आरक्षित / RESV. UP TO 918

कोच COACH	सीट/बर्थ SEAT/BERTH	लिंग SEX	आयु AGE	यात्रा प्राधिकार T.AUTHORITY	रियायत CONC	आ.शु. R.FEE	श.प्र. S.CH.	सु.प्र. SF.CH	वाउचर ₹ VOUCH.₹	कु.नकद ₹ T.CASH ₹
S2	2 MB	M	33	AIP1874254		80	376	80		1860
S2	3 UB	M	33							
S2	5 MB	F	26							
S2	6 UB	F	19							

RS.ONE EIGHT SIX ZERO ONLY
TICKET VALID ONLYWITH PRINTED ORG IDPROOF
NO REFUND ON CNFD TATKALTKT

TAMIL NADU EXP BRD NAGPUR SCH DEP 26-02 14:20 ARR 27-02 07:00
918 24-02-2012 15:35 NGP 21 VIA JHS

आयोडीनयुक्त नमक के प्रतिदिन सेवन से आप स्वस्थ रह सकते हैं
और आयोडीन की कमी से बच सकते हैं।

1. PNR number:----------

2. Ticket number:----------

3. Number of passengers:----------

4. The fare(the cost of the ticket) :----------

5. The coach number :----------

II.C.(ii) Complete the sentences. **(½ x 5 = 2 ½ marks)**

1. Some people do not switch off the engines of their vehicle even while waiting at the level crossing so there was a lot of _____.

2. Worker bees make the hive and looks after the_____.

3.Anita wants to become a wholesaler so that she can help the villagers to get the _____.

4.If you use the mixture of rose water and glycerin on your skin during winter, your skin will not _____.

5. Girl star is a project which tells extraordinary tales of ordinary girls who have changed their life by_____.

III Application (20 marks)

III.A.(i)Choose the correct answer from the bracket and fill in the blanks.

(1x5= 5 marks)

1.In Malayalam mother's mother is called as _____**.**

(Ammumma / Valiyamma)

2.Animal with ear on the top of its head is _____.**(elephant /rabbit)**

3. We may slip and fall if we walk on _____ snow**.(frozen / soft)**

4.People _____ be punished for hunting animals by law**.(can / cannot)**

5.Worker bees collect _____from flowers.**(honey / nectar)**

III.A.(ii) Strike off the word which does not belong to the group.

(1x5= 5 marks)

1. rose	sunflower	lizard	marigold
2.queen- ant	worker-ant	soldier-ant	king-ant
3.cricket	football	kabaddi	neem
4. bus	auto-rickshaw	boat	car
5. lion	crow	parrot	sparrow

III.B (i) Who am I? **(1x3 = 3 marks)**

1. I am called the ship of the desert. In desert area students go to school in my cart. I am_____

2. I have a huge body and big ears. I flap my ears to keep myself cool. I love to play in mud and water. I am_____.

3. I look after the safety and security of passengers and their luggage in the train and platform. I am_____

III.B (ii) Identify the sports personalities and tick the correct name.

(1 x 2= 2marks)

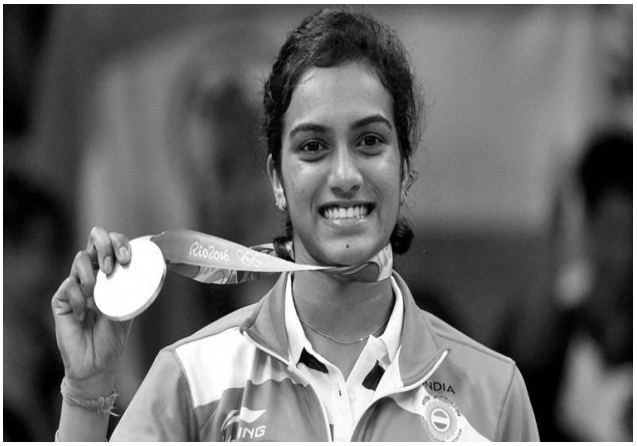

(Sania Mirza / P V Sindhu)

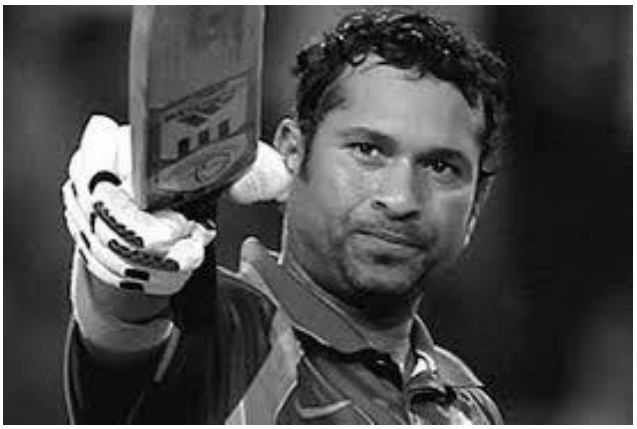

(Sachin Tendulkar / Virat Kohli)

III.C.(i). Answer the following in one or two sentences. (1x3= 3marks)

1. What are the materials used for the construction of the house now a days.

_____

2. Write two uses of flowers ?

_____

_____

3. How many members are there in your family?

_____

III.C.(ii). Draw and colour a flower of your choice and label two parts of it.

(2marks)